Telling time - 5 minute intervals

Grade 2 Time Worksheet

Write the time below each clock.

1.

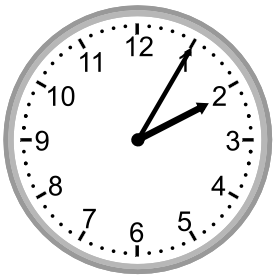

2.

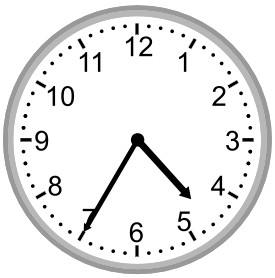

3.

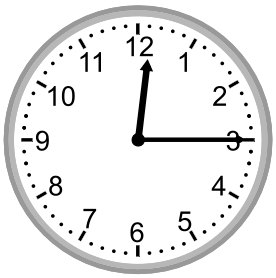

4.

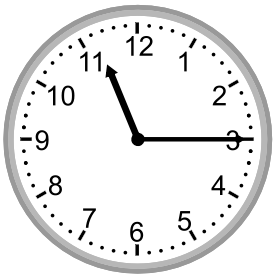

5.

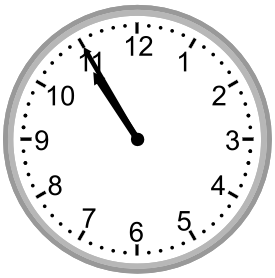

6.

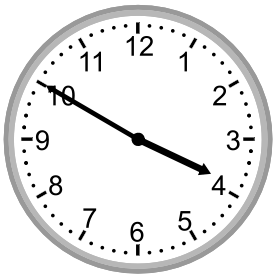

7.

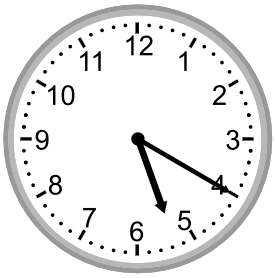

8.

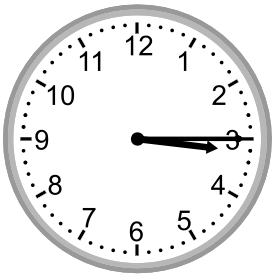

9.

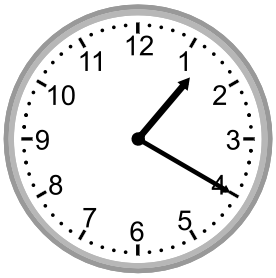

© www.k5learning.com

Telling time - 5 minute intervals

Grade 2 Time Worksheet

Write the time below each clock.

1.

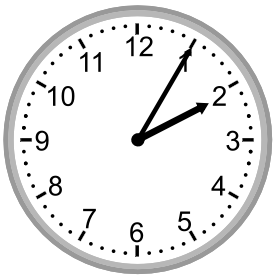

2:05

2.

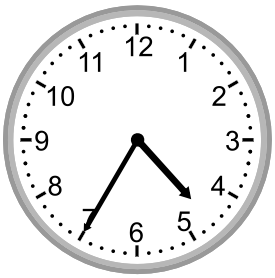

4:35

3.

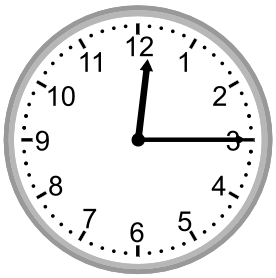

12:15

4.

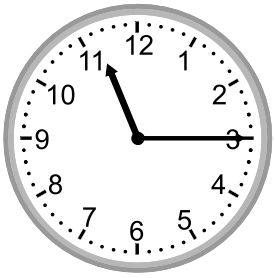

11:15

5.

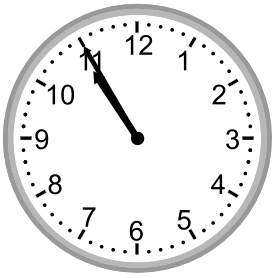

10:55

6.

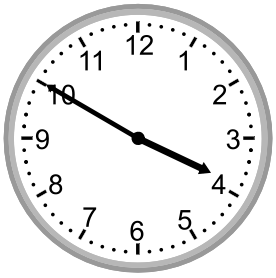

3:50

7.

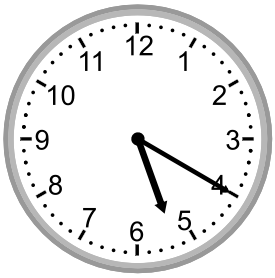

5:20

8.

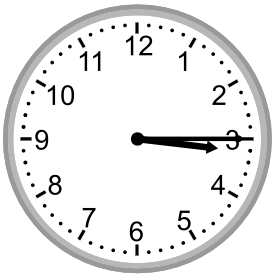

3:15

9.

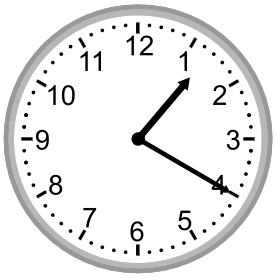

1:20

© www.k5learning.com

Telling time - 5 minute intervals

Grade 2 Time Worksheet

Write the time below each clock.

1.

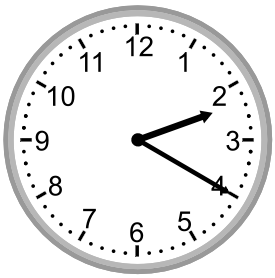

2.

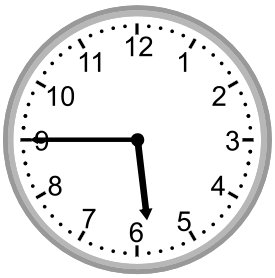

3.

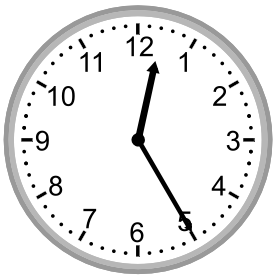

4.

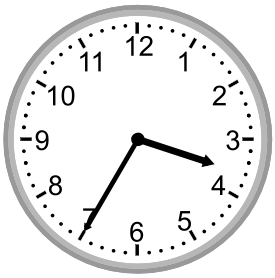

5.

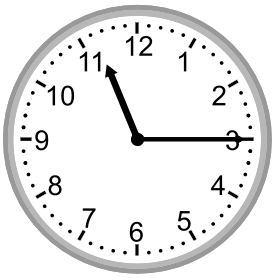

6.

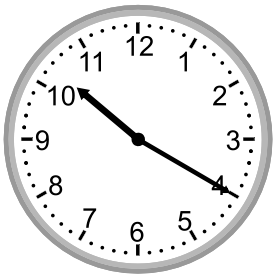

7.

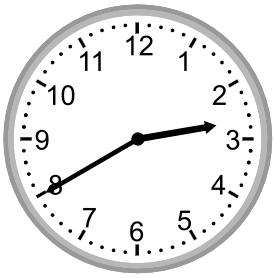

8.

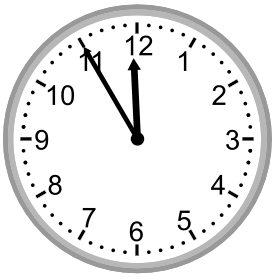

9.

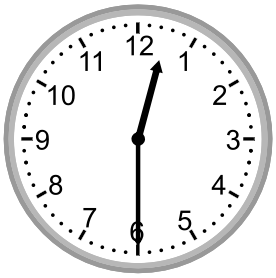

© www.k5learning.com

Telling time - 5 minute intervals

Grade 2 Time Worksheet

Write the time below each clock.

1.

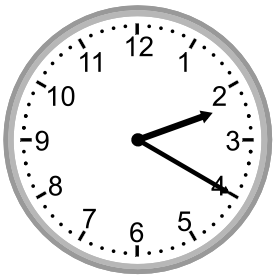

2:20

2.

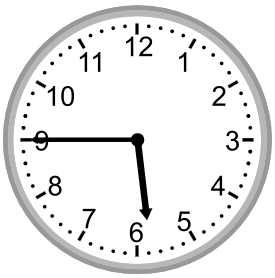

5:45

3.

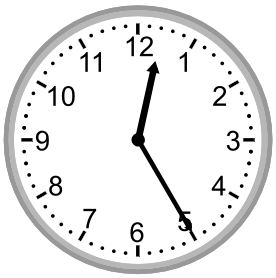

12:25

4.

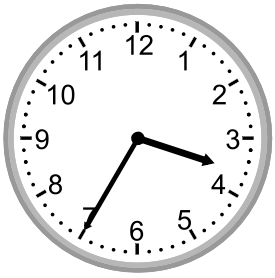

3:35

5.

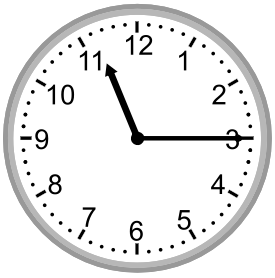

11:15

6.

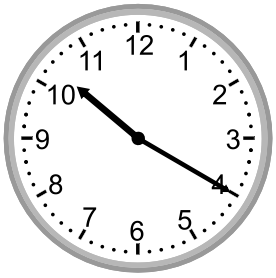

10:20

7.

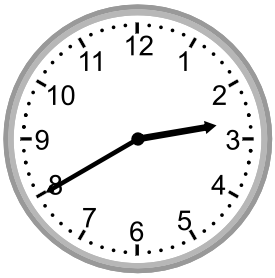

2:40

8.

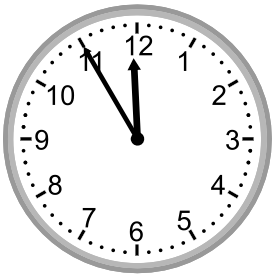

11:55

9.

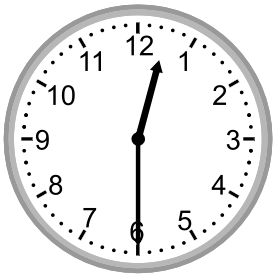

12:30

© www.k5learning.com

Telling time - 5 minute intervals

Grade 2 Time Worksheet

Write the time below each clock.

1.

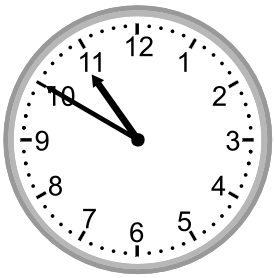

2.

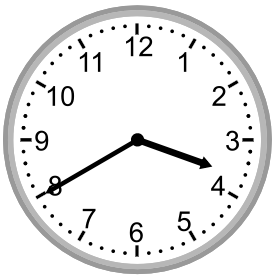

3.

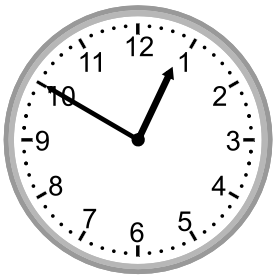

4.

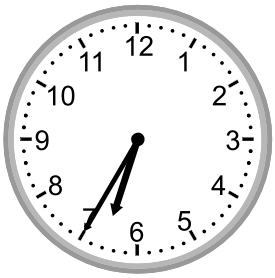

5.

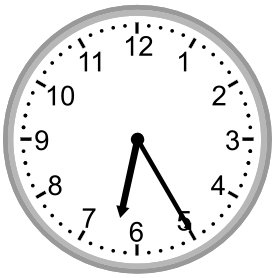

6.

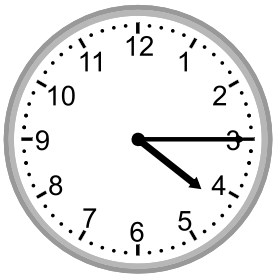

7.

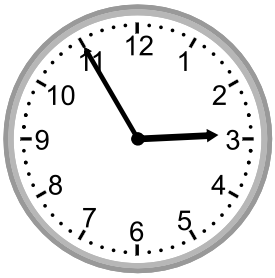

8.

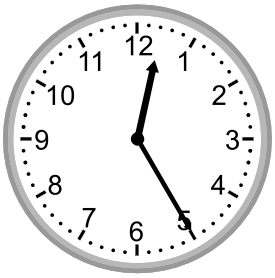

9.

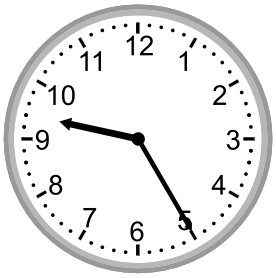

© www.k5learning.com

Telling time - 5 minute intervals

Grade 2 Time Worksheet

Write the time below each clock.

1.

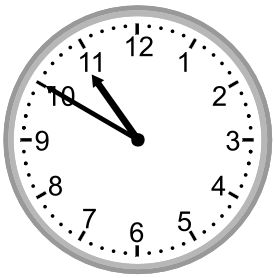

10:50

2.

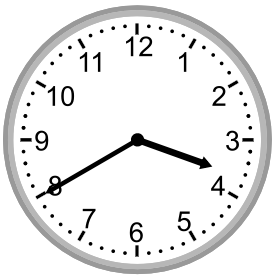

3:40

3.

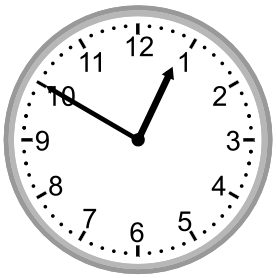

12:50

4.

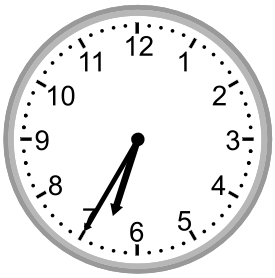

6:35

5.

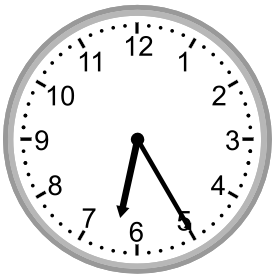

6:25

6.

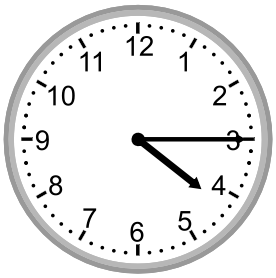

4:15

7.

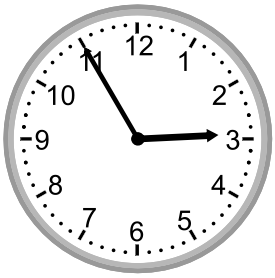

2:55

8.

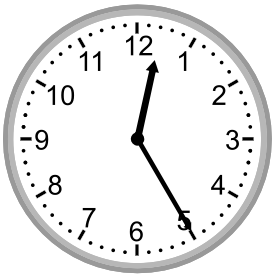

12:25

9.

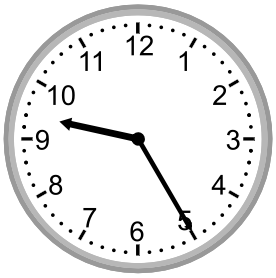

9:25

© www.k5learning.com

Telling time - 5 minute intervals

Grade 2 Time Worksheet

Write the time below each clock.

1.

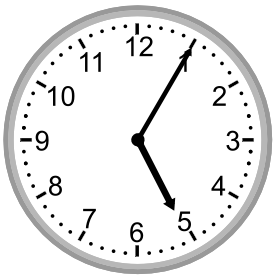

2.

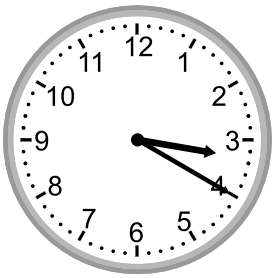

3.

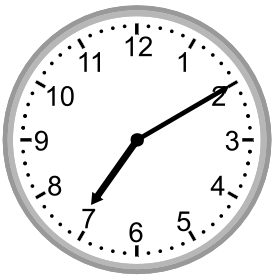

4.

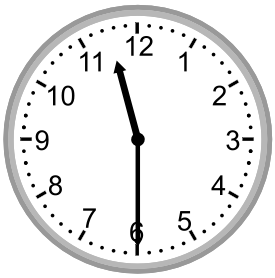

5.

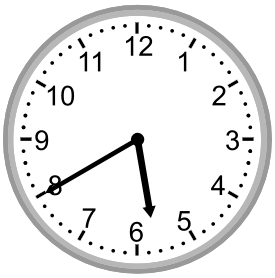

6.

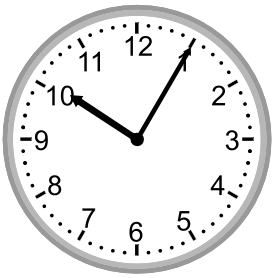

7.

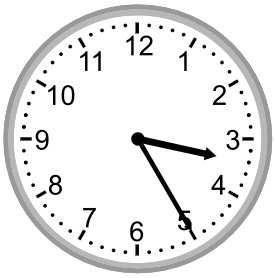

8.

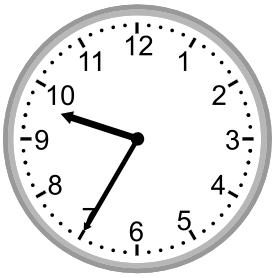

9.

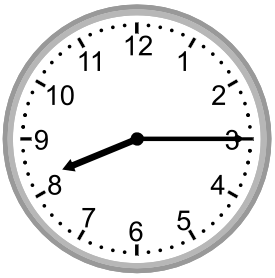

© www.k5learning.com

Telling time - 5 minute intervals

Grade 2 Time Worksheet

Write the time below each clock.

1.

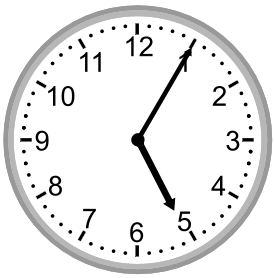

5:05

2.

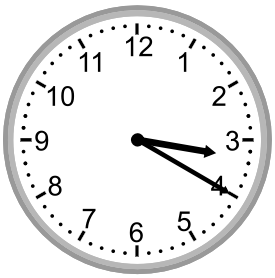

3:20

3.

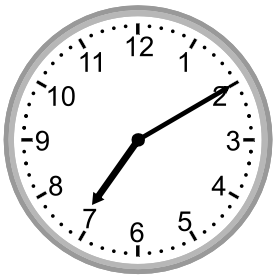

7:10

4.

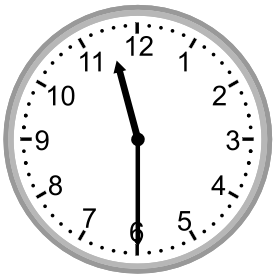

11:30

5.

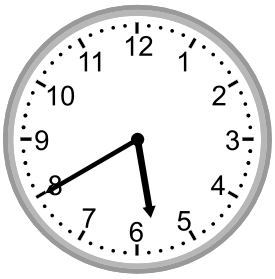

5:40

6.

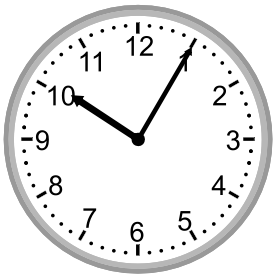

10:05

7.

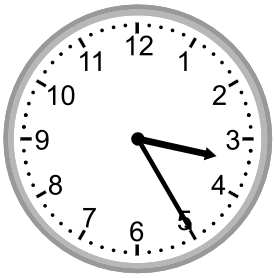

3:25

8.

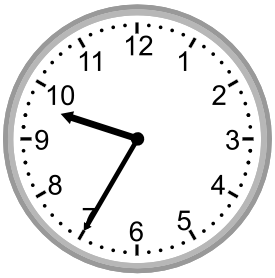

9:35

9.

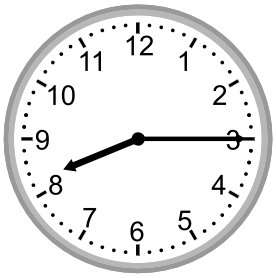

8:15

© www.k5learning.com

Telling time - 5 minute intervals

Grade 2 Time Worksheet

Write the time below each clock.

1.

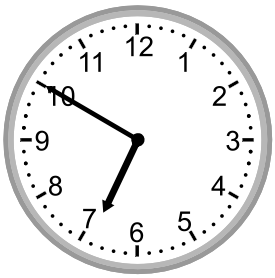

2.

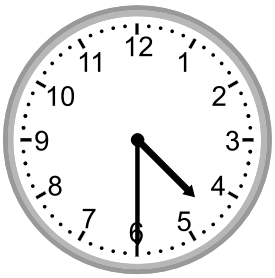

3.

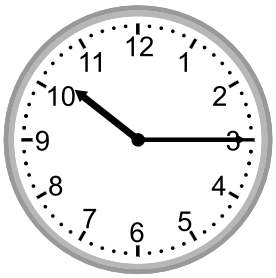

4.

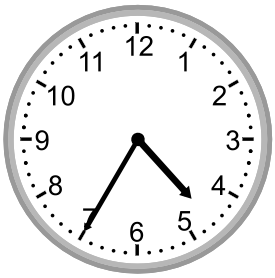

5.

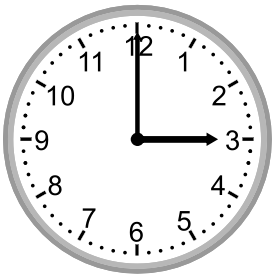

6.

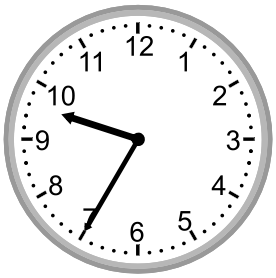

7.

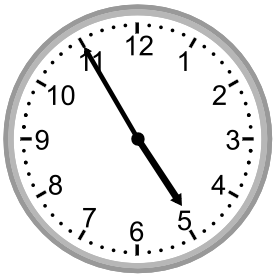

8.

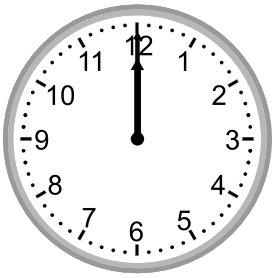

9.

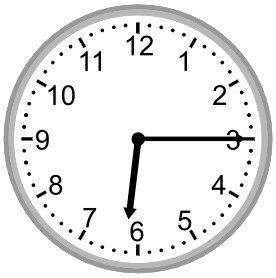

© www.k5learning.com

Telling time - 5 minute intervals

Grade 2 Time Worksheet

Write the time below each clock.

1.

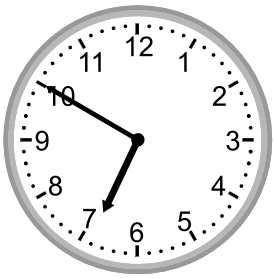

6:50

2.

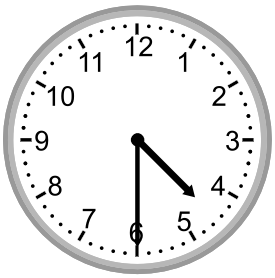

4:30

3.

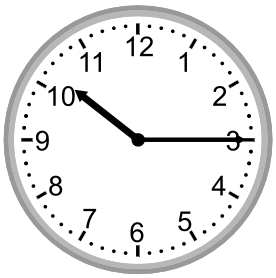

10:15

4.

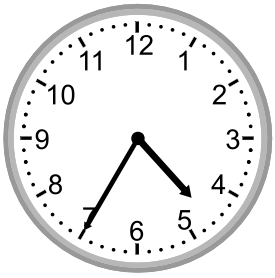

4:35

5.

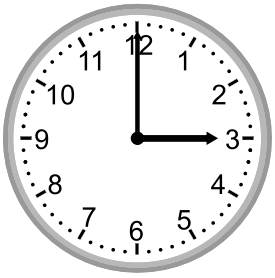

3:00

6.

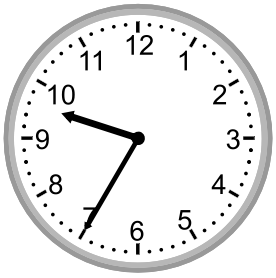

9:35

7.

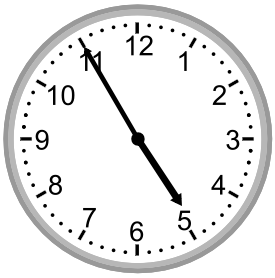

4:55

8.

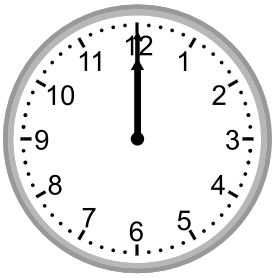

12:00

9.

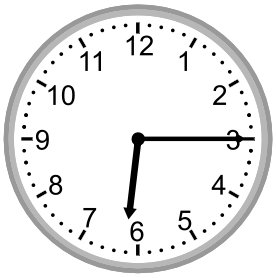

6:15

© www.k5learning.com

Telling time - 5 minute intervals (draw the clock)

Grade 2 Time Worksheet

Draw the time shown on each clock.

1. 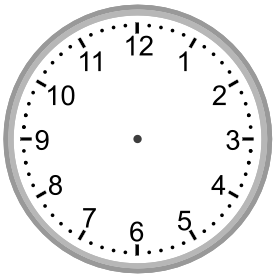

10:30

2. 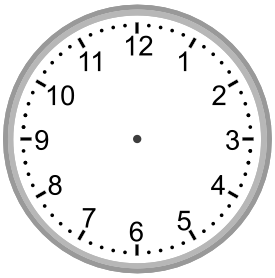

4:05

3. 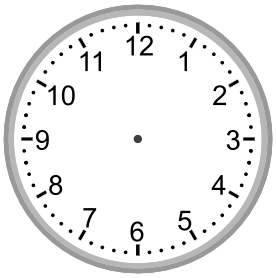

1:15

4. 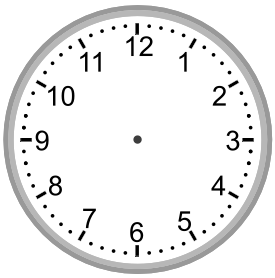

5:50

5. 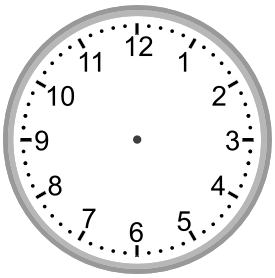

11:35

6. 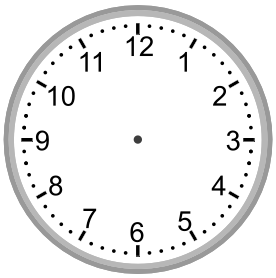

7:45

7. 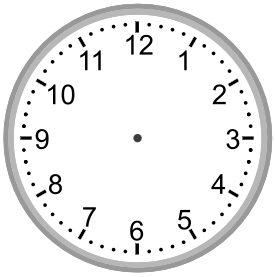

4:10

8. 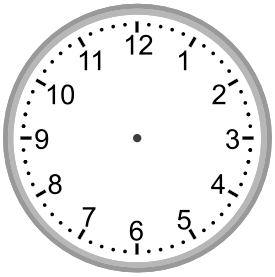

12:00

9. 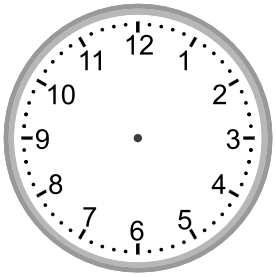

4:25

© www.k5learning.com

Telling time - 5 minute intervals (draw the clock)

Grade 2 Time Worksheet

Draw the time shown on each clock.

1.

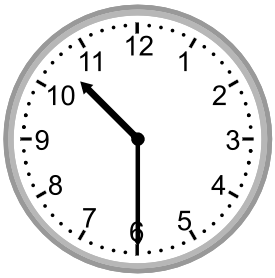

10:30

2.

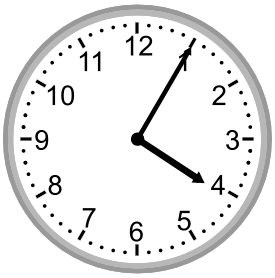

4:05

3.

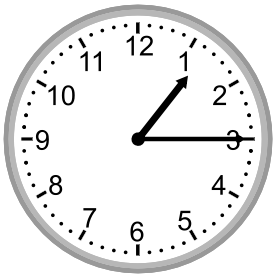

1:15

4.

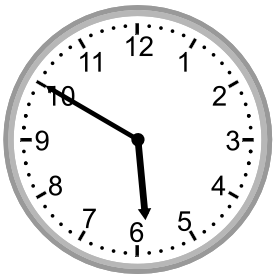

5:50

5.

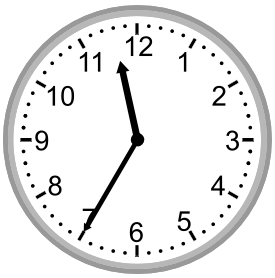

11:35

6.

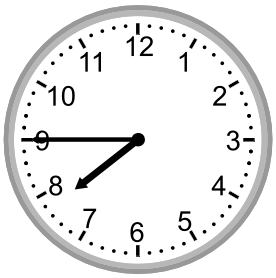

7:45

7.

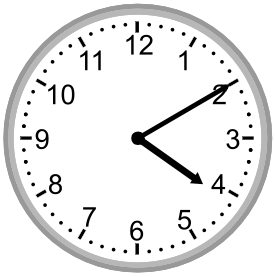

4:10

8.

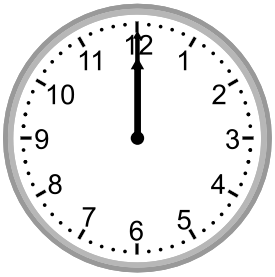

12:00

9.

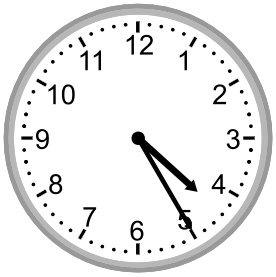

4:25

© www.k5learning.com

Telling time - 5 minute intervals (draw the clock)

Grade 2 Time Worksheet

Draw the time shown on each clock.

1.

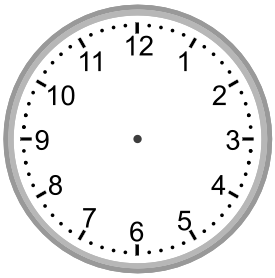

4:40

2.

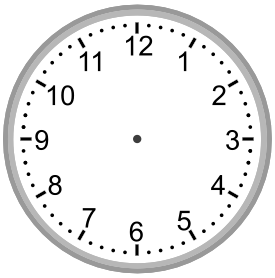

8:50

3.

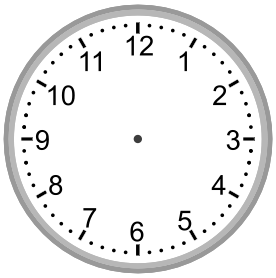

6:45

4.

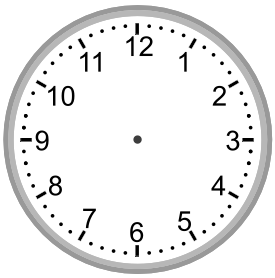

2:40

5.

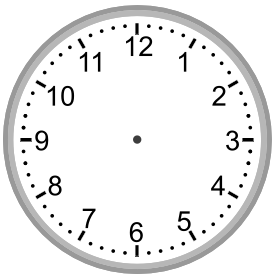

3:25

6.

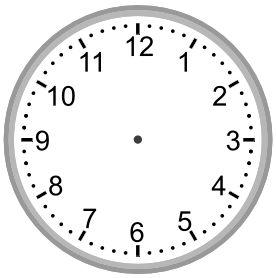

2:25

7.

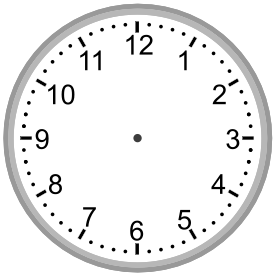

12:55

8.

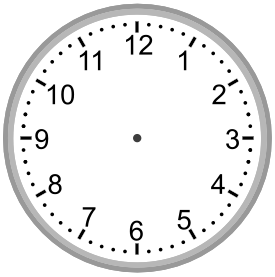

12:20

9.

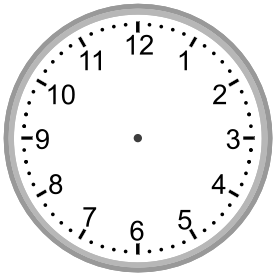

7:30

© www.k5learning.com

Telling time - 5 minute intervals (draw the clock)

Grade 2 Time Worksheet

Draw the time shown on each clock.

1.

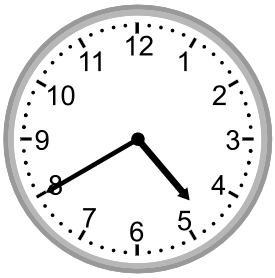

4:40

2.

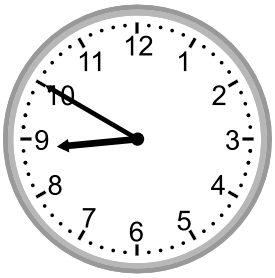

8:50

3.

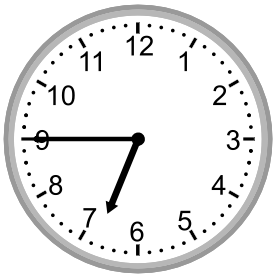

6:45

4.

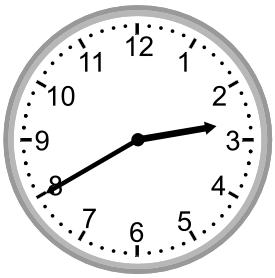

2:40

5.

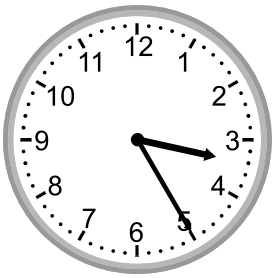

3:25

6.

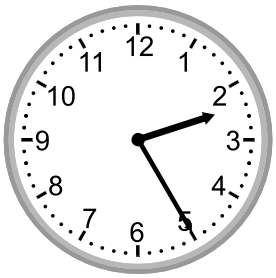

2:25

7.

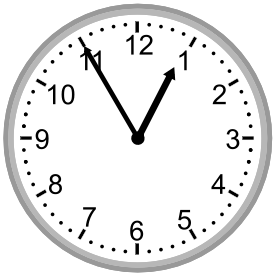

12:55

8.

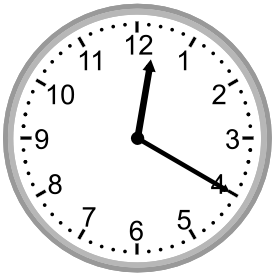

12:20

9.

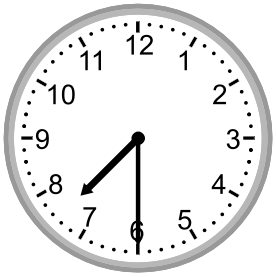

7:30

© www.k5learning.com

Telling time - 5 minute intervals (draw the clock)

Grade 2 Time Worksheet

Draw the time shown on each clock.

1. 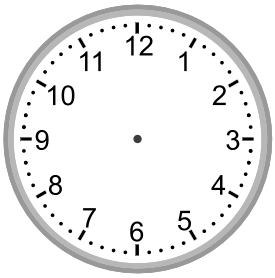
9:25

2. 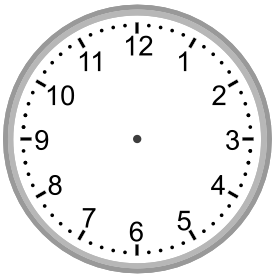
7:50

3. 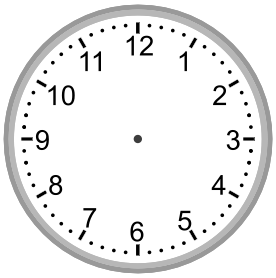
1:40

4. 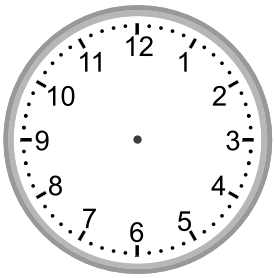
10:15

5. 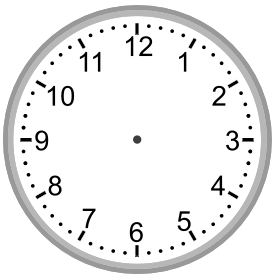
1:20

6. 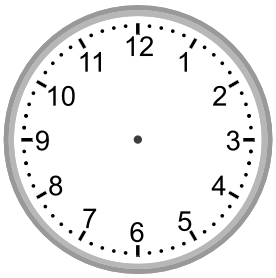
9:45

7. 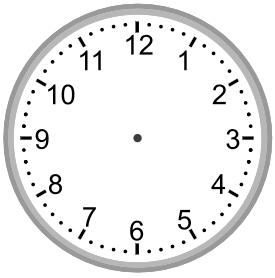
7:25

8. 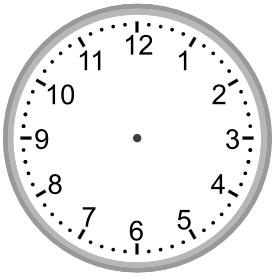
6:40

9. 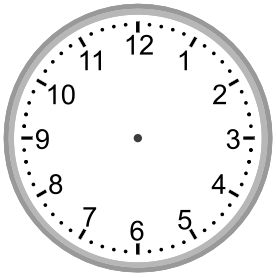
4:55

© www.k5learning.com

Telling time - 5 minute intervals (draw the clock)

Grade 2 Time Worksheet

Draw the time shown on each clock.

1.

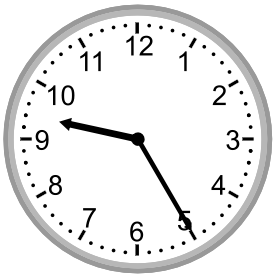

9:25

2.

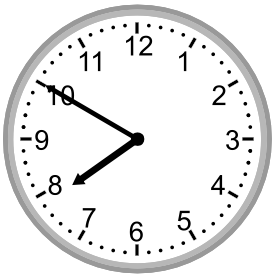

7:50

3.

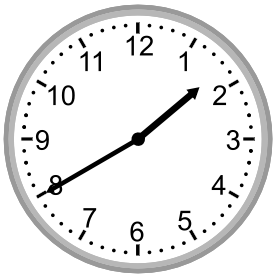

1:40

4.

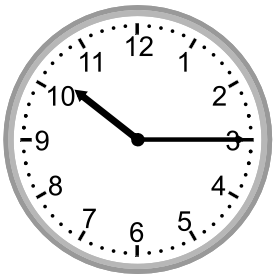

10:15

5.

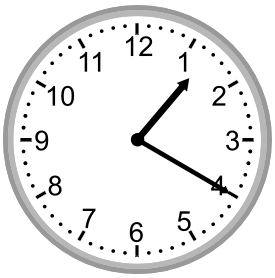

1:20

6.

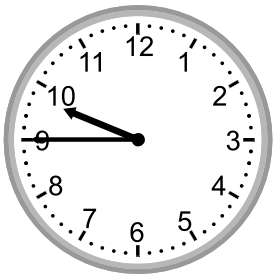

9:45

7.

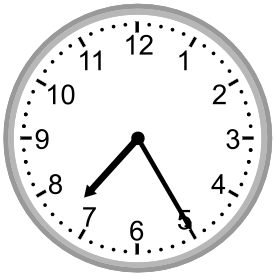

7:25

8.

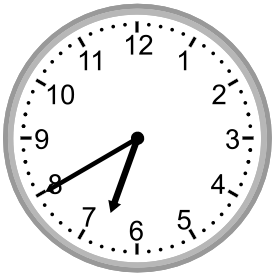

6:40

9.

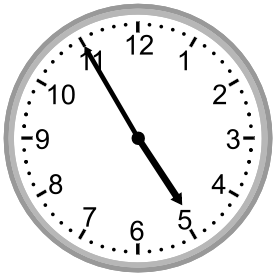

4:55

© www.k5learning.com